Pizza Fractions

Show how much pizza slices are left when the pizza boy checks on the pizzas.

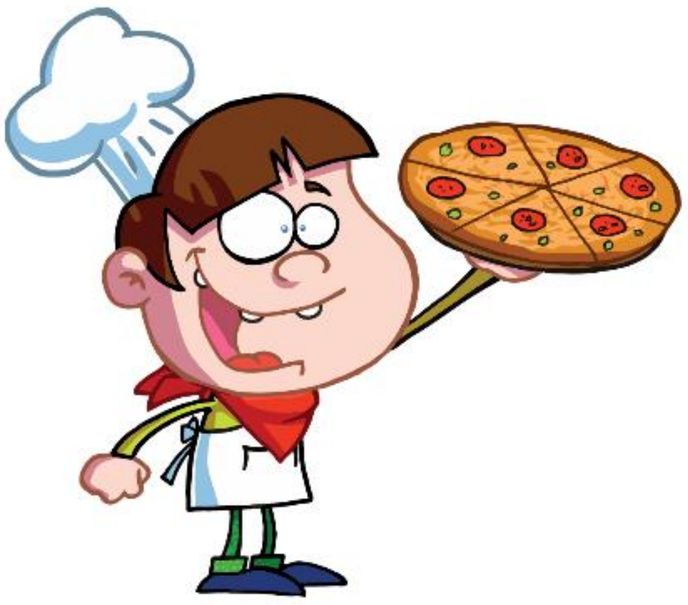

Draw me a pizza that has 1/2 left.

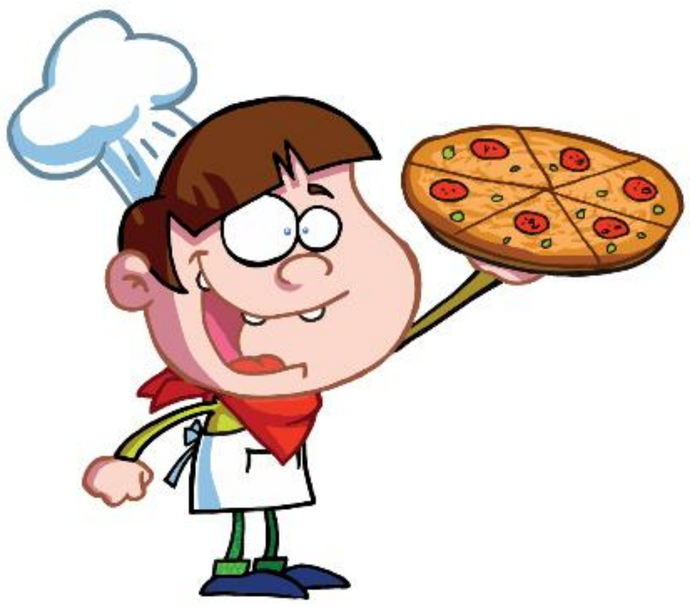

Draw me a pizza that has 5/6th left.

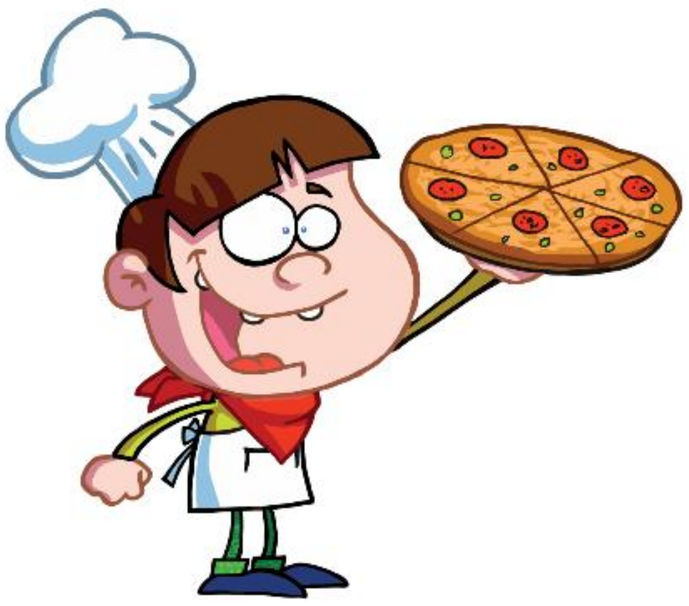

Draw me a pizza that has 3/6th left.

© kidscanhavefun.com